Fractions

Directions: Write the fraction that the picture represents in both *fraction form* (½) as well as *word form* (one half).

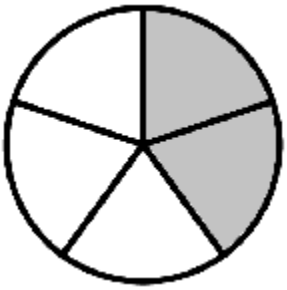

Example:

2/5 _____

two fifths _____

1.

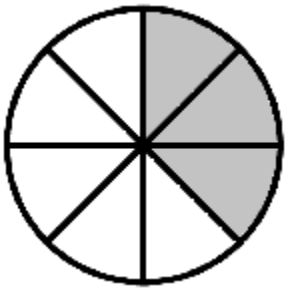

_____

_____

2.

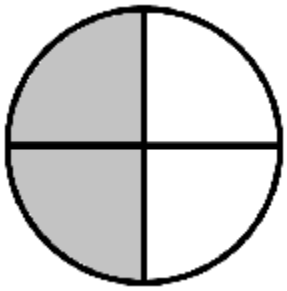

_____

_____

3.

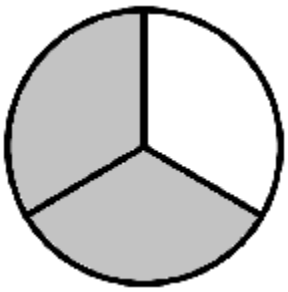

_____

_____

4.

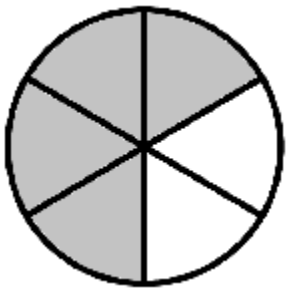

_____

_____

5.

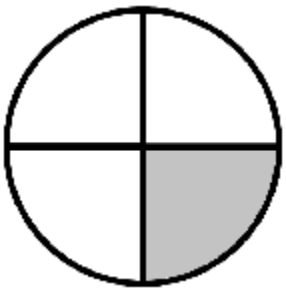

_____

_____

6.

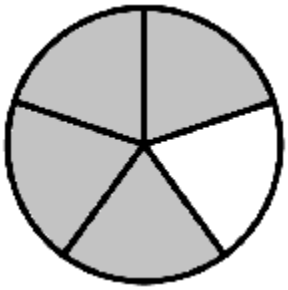

_____

_____