Name: _____ Date: _____

What 3D shape is this?

Cut and paste the pictures.

cone 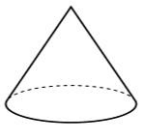

cylinder 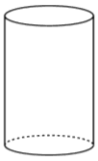

sphere 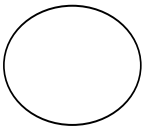

cube 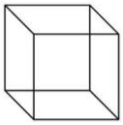

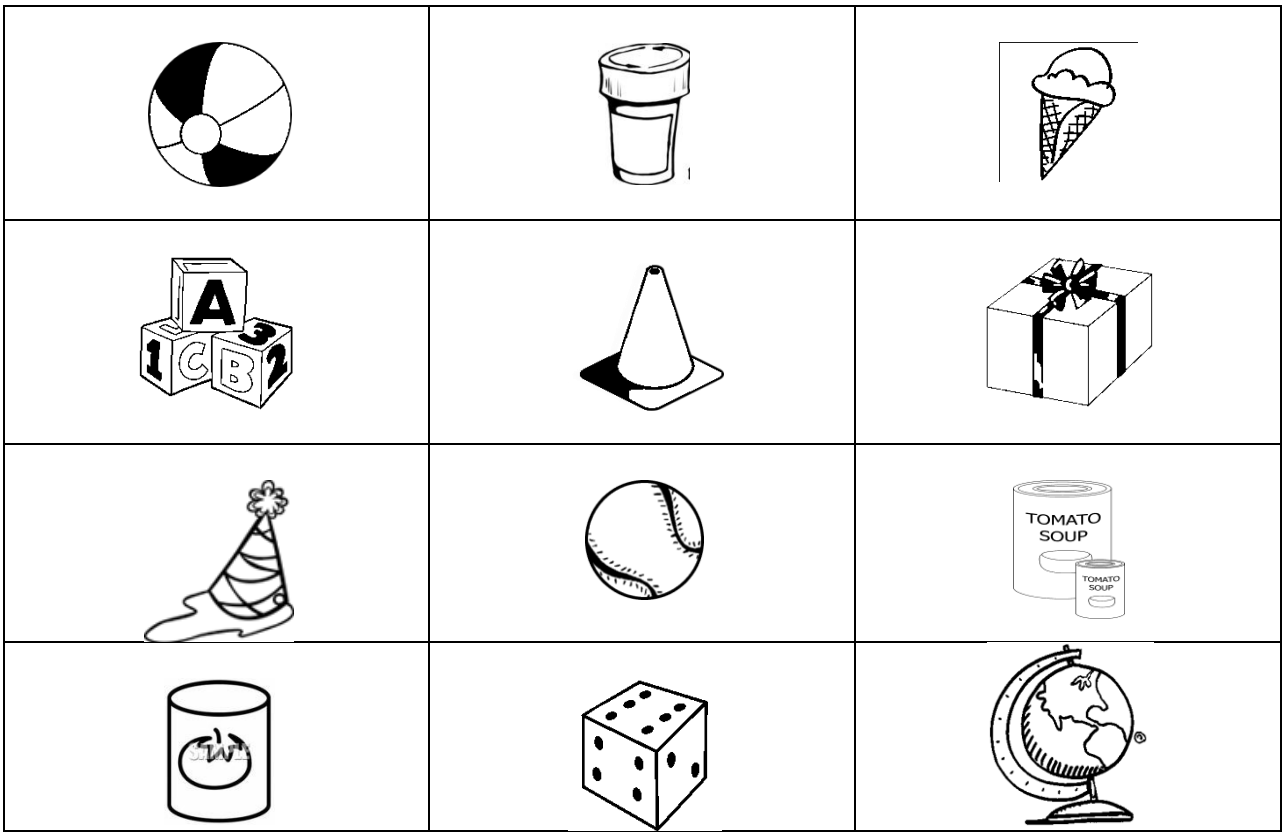
A
1
C
B
2
TOMATO SOUP
TOMATO SOUP

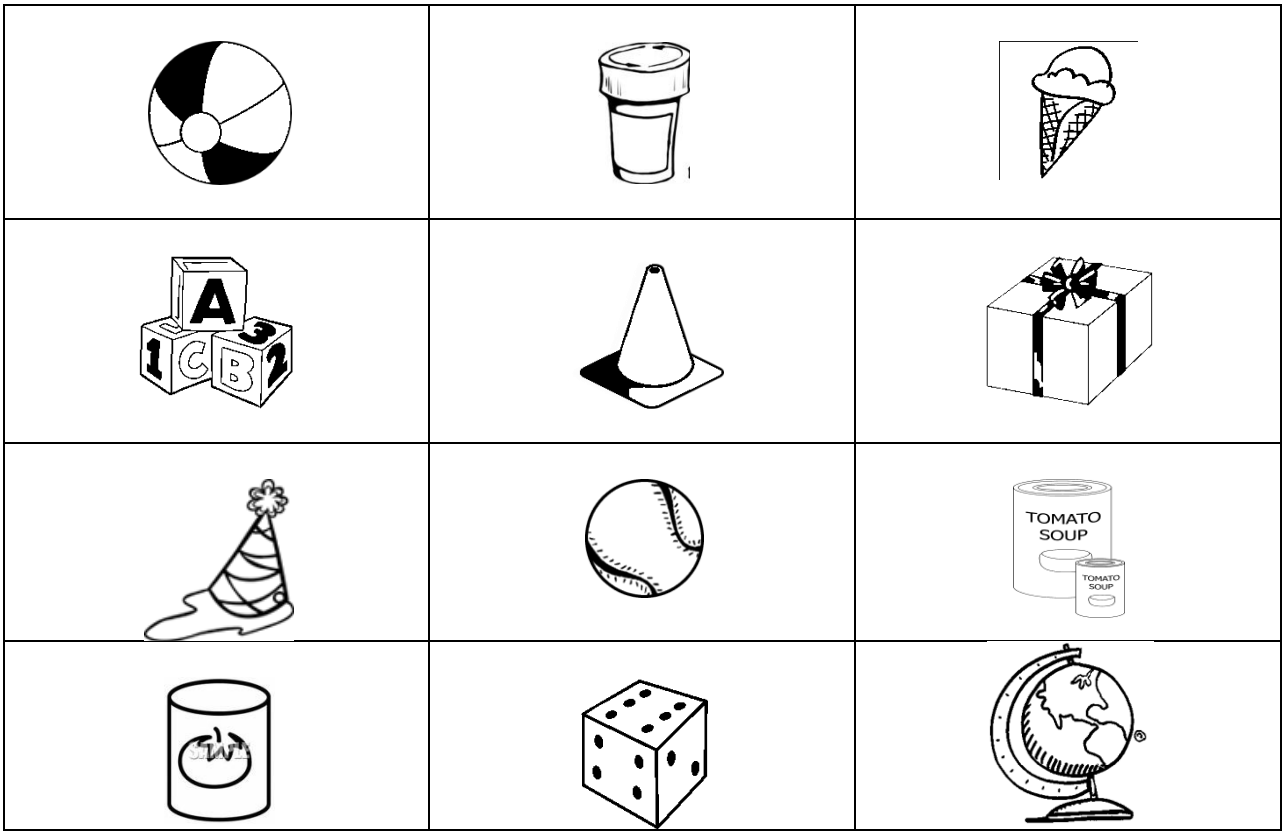
A
1
C
B
2
TOMATO SOUP
TOMATO SOUP

Name: _____ Date: _____

Find and draw something that is a:

cone 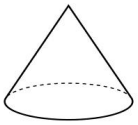

cylinder 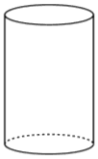

sphere 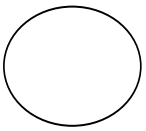

cube 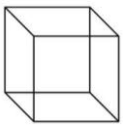

Name: _____ Date: _____

Recognizing 3D Shapes

Directions: Match the shapes.

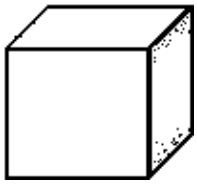

cube

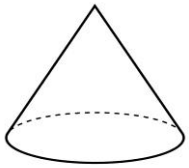

cone

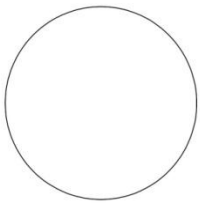

sphere

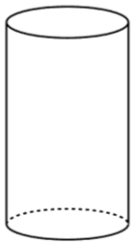

cylinder

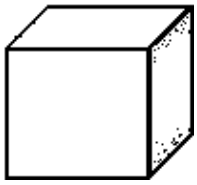

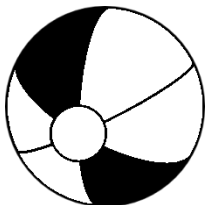

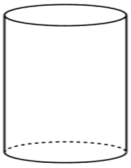

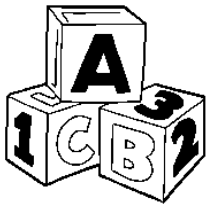

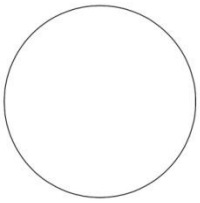

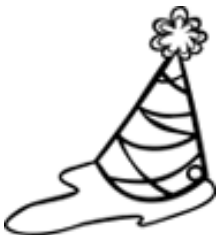

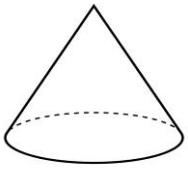

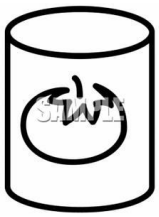

Name: _____ Date: _____

Flat Surfaces on 3D Shapes

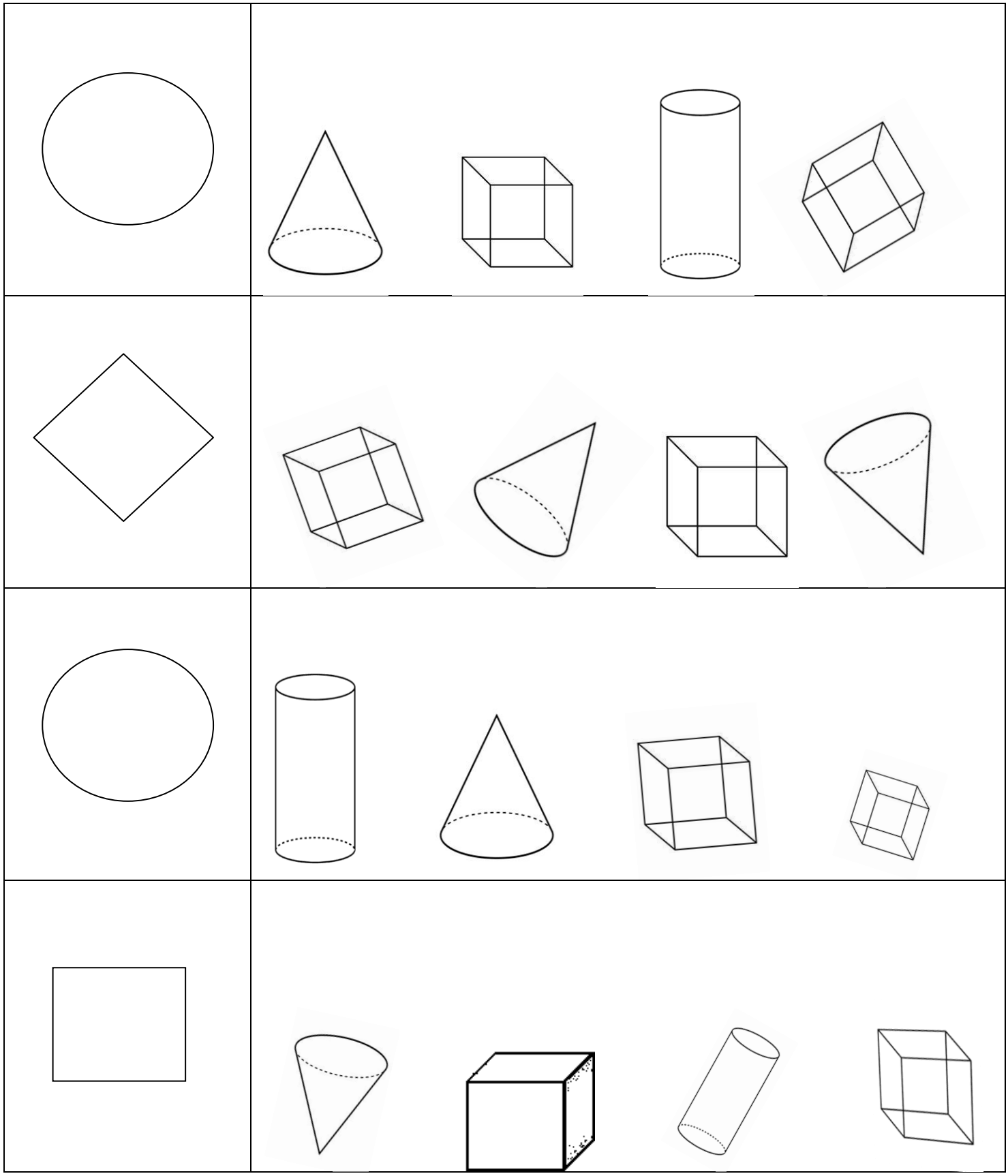

Directions: Circle the 3D shapes with a flat surface that matches the shapes on the left.

Name: _____ Date: _____

Flat Surfaces on 3D Shapes

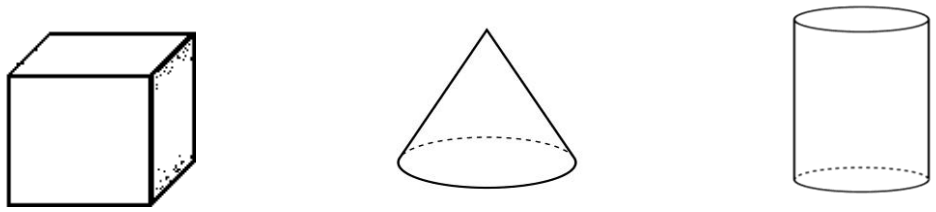

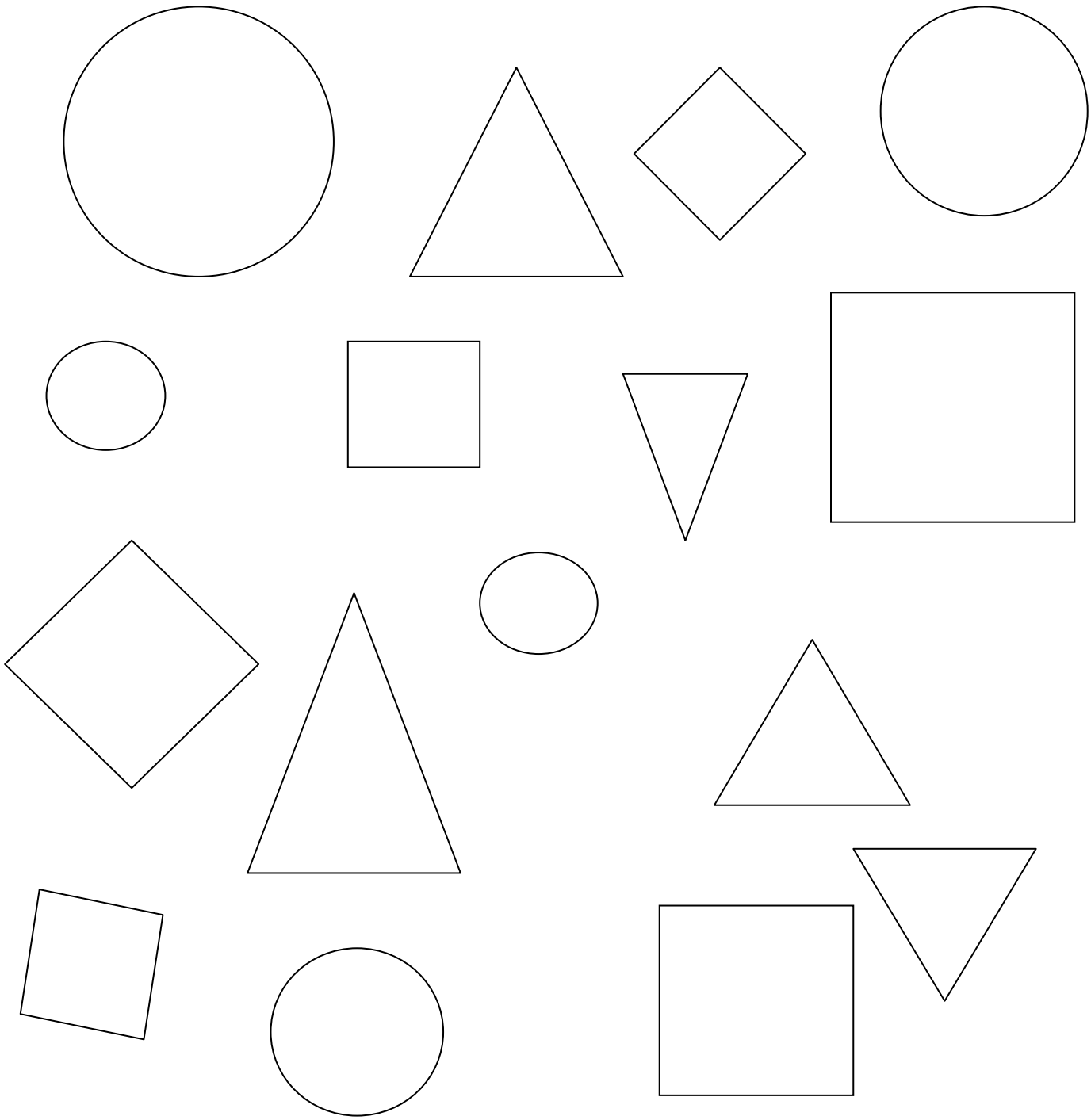

Directions: Color the matching flat surface of the cone and the cylinder RED,
Then have children color the matching flat surface of the cube YELLOW.