Counting: Tens and Ones

Circle each complete group of ten. Write how many tens, how many ones, and how many in all. For example:

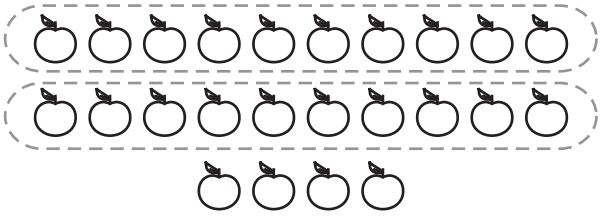

2 tens + 4 ones = 24

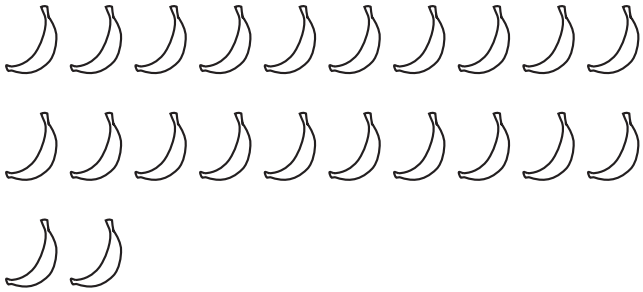

_____ tens + _____ ones = _____

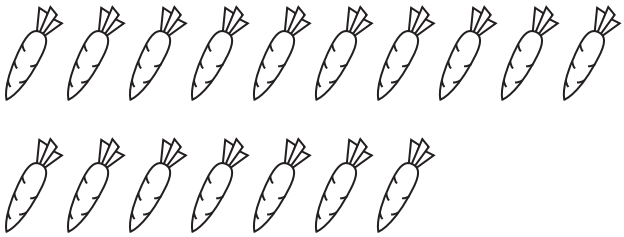

_____ tens + _____ ones = _____

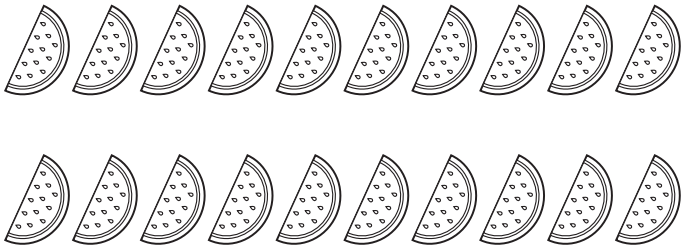

_____ tens + _____ ones = _____

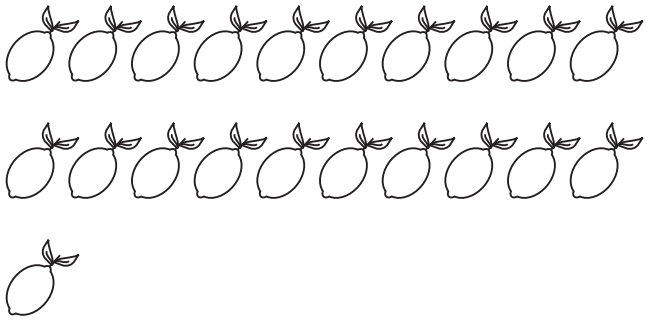

_____ tens + _____ ones = _____

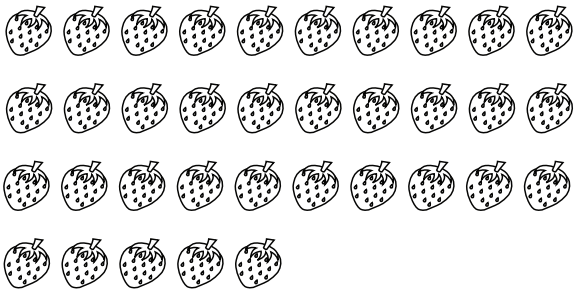

_____ tens + _____ ones = _____

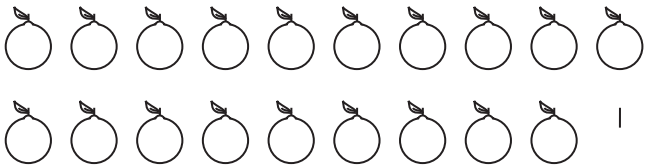

_____ tens + _____ ones = _____

education.com Copyright © 2012 - 2013 by Education.com