Name _____

How Tall Is Each Dog?

Directions: Use the dog bone measuring tape below to measure each dog from the bottom line to the top line. Write how many dog bones tall each dog is in on the lines provided.

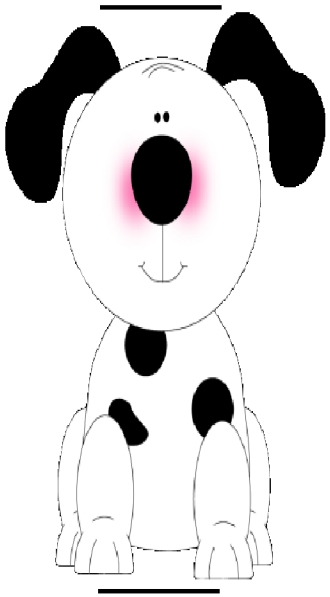

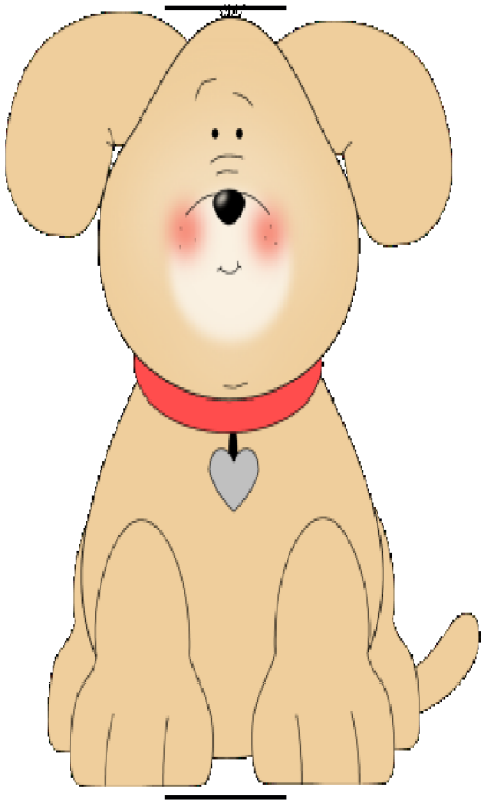

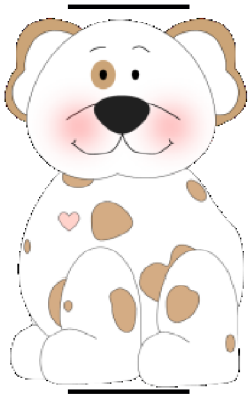

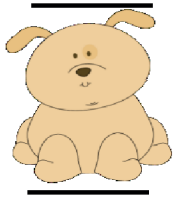

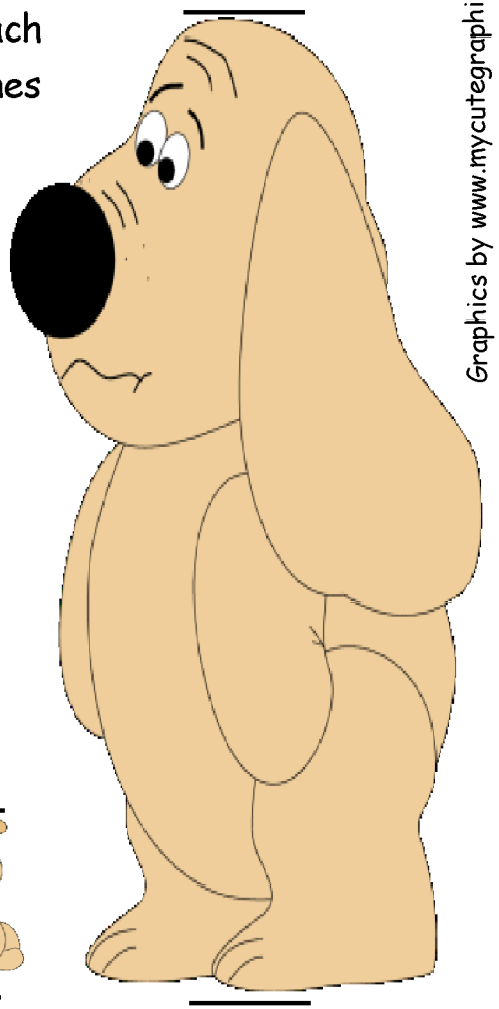

1. _____ bones tall

2. _____ bones tall

3. _____ bones tall

4. _____ bones tall

5. _____ bones tall

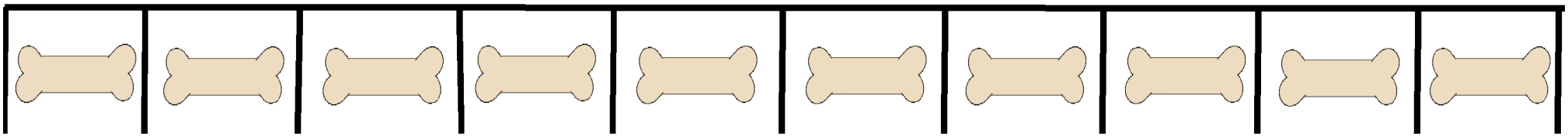

Graphics by www.mycutegraphics.com

Also cut on the black line at each end.

Answer Key

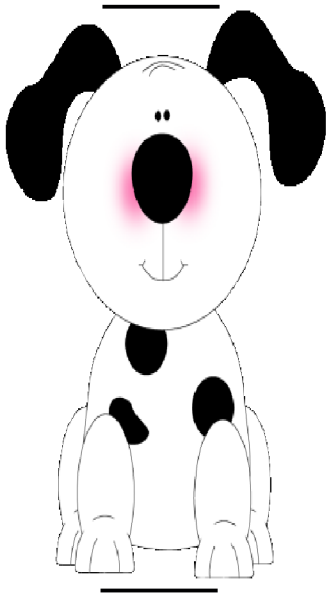

1. 3 bones tall

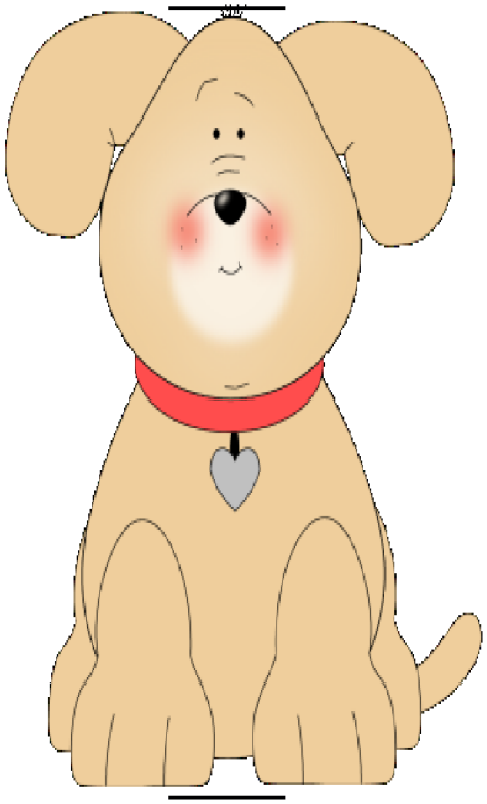

2. 4 bones tall

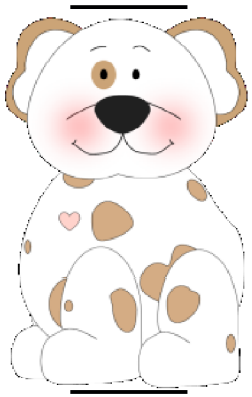

3. 2 bones tall

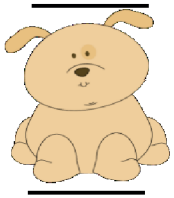

4. 1 bones tall

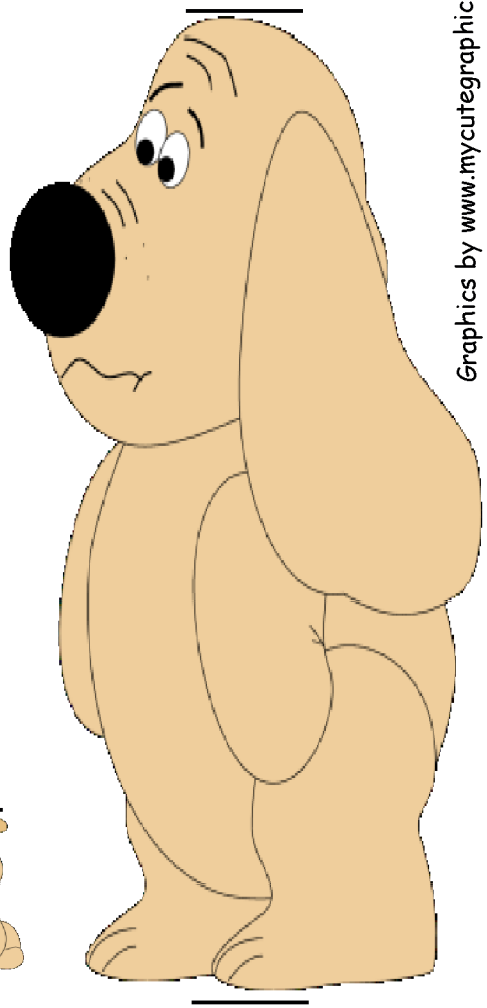

5. 5 bones tall

Graphics by www.mycutegraphics.com