Name: _____

Fractions

Directions: Write the fraction for the shaded part of each fraction.

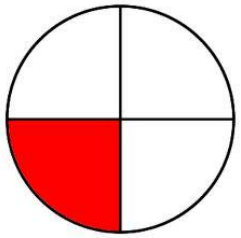

_____

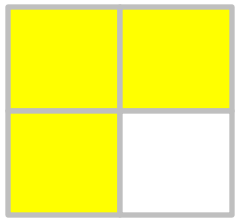

_____

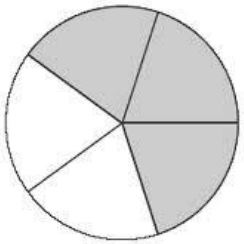

_____

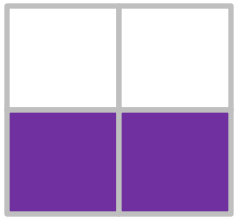

_____

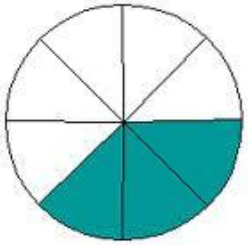

_____

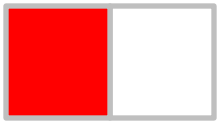

_____

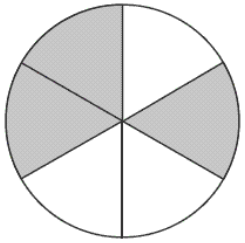

_____

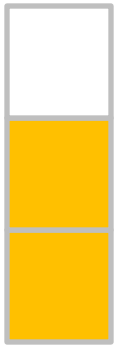

_____

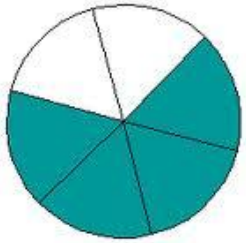

_____

Created by: D. Baker © 2012

Name: _____

Fractions

Directions: Write the fraction for the shaded part of each fraction.

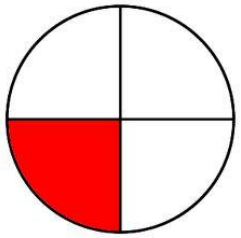

$\frac{1}{4}$

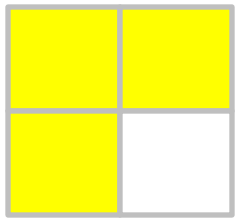

$\frac{3}{4}$

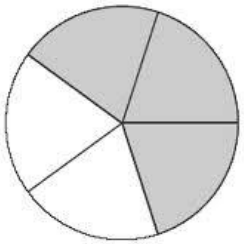

$\frac{3}{5}$

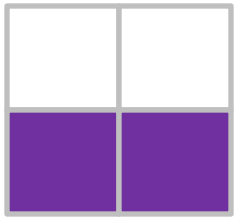

$\frac{2}{4}$

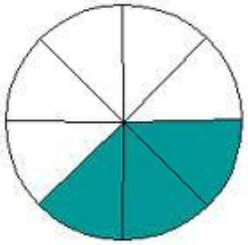

$\frac{3}{8}$

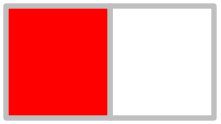

$\frac{1}{2}$

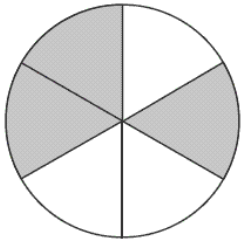

$\frac{3}{6}$

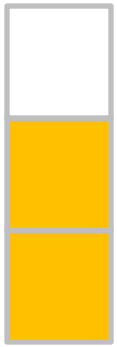

$\frac{2}{3}$

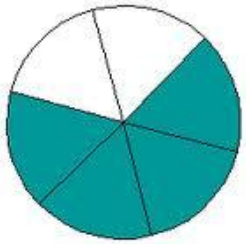

$\frac{4}{6}$

Created by: D. Baker © 2012